Thakur Educational Trust's (Regd.)

THAKUR VIDYA MANDIR HIGH SCHOOL & JUNIOR COLLEGE

III Terminal Examination 2016-17

Subject : E.V.S

Std: III **MARKS: 80**

DATE - 10/04/17 **Time : 2.45 hrs**

IA] Fill in the blanks : 10

1) Ice is the _____ state of water.
2) Hard and rough tooth powders can damage our _____.
3) Many of our festivals are linked with _____ and the environment.
4) There are _____main directions.
5) In the _____ season, the climate is cool and pleasing.
6) When a baby is born, everyone is _____.
7) We must treat all women with _____.
8) _____ develop from flowers.
9) _____ are needed to build cooperation.
10) Tuberose blooms at _____ .

IB] Answer the following in one word : 10

1) Festival that marks the end of winter.
2) The part that joins the head and the torso.
3) Name of your continent.
4) The season we get sugarcane juice.
5) Name of your nation.
6) The main raw material in bakery industry.
7) Place where ice is made on a large scale.
8) The festival celebrated in Kerala.
9) Capital of Maharashtra.
10) It is available plenty in the sea.

IC] State whether the following statements are True or False : 5

1) Every substance dissolves in water. _____
2) We must help each other in times of difficulty. _____
3) Community life is interdependent. _____
4) Sticks from any plants can be used to clean the teeth. _____
5) All expensive foods are good for health. _____

I D] Match the pairs : **5**

A	B
1) mango pulp	a) before eating
2) no two persons	b) good health
3) wash hands	c) summer
4) rules	d) are alike
5) regular exercise	e) are same for everybody

II A] Name the following : **10**

1) Two chores which are done every day in a family.
2) Any two nocturnal animals.
3) Any two festivals related with agriculture.
4) Any two service providing occupations.
5) Any two types of clothes men wear.

II B] Write the missing links : **4**

1) _____ : Fruit processing : Jam/Jelly
2) Cotton : _____ : Textile
3) Cane : Weaving : _____
4) Sugar cane : _____ : Sugar industry

II C] Answer in one sentence : **10**

1) What do the seasons indicate?
2) Who takes care of us when we are ill?
3) What is an organ?
4) Which direction does the magnetic needle show ?
5) Which is the best way to brush your teeth?
6) Which things does the season influence?
7) What do ants walking in a queue imply?
8) When do a plant begin to flower?
9) What is the use of an index?
10) When does the day start?

III A] Give reasons : **8**

1) We need to change types of clothes according to season.
2) We study the environment.
3) Birds build nest.
4) We should respect our elders.

III B] Answer in brief : **15**

1) Write in brief about the importance of farming in India.
2) When are new leaves given out by plants?
3) What is rumination?
4) Why should we take care of our environment?
5) What is the cycle of season ?

III C] Draw and label the missing phases of the moon : **3**

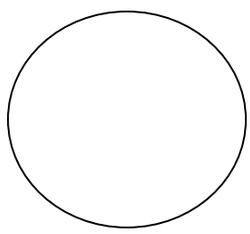 FULL MOON	?	?
?	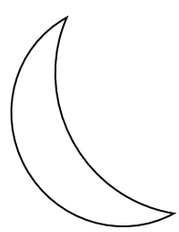 CRESCENT	NEW MOON

All the best

ठाकुर विद्या मंदिर हायस्कूल एण्ड ज्युनियर कॉलेज
तृतीय सत्र परीक्षा – **2016–17**

नाम _____ वर्ग _____

कमांक

विषय – हिन्दी

अंक – **30**

दिनांक : **08.04.2017** कक्षा – तीसरी समय : **1** घंटा **30** मिनट

प्र. **1**. बारहखडी लिखिए : **(Write Barahkhadi)**

2

1) म _____ _____ _____ _____ _____

_____ _____ _____ _____ _____ _____

2) व _____ _____ _____ _____ _____

_____ _____ _____ _____ _____ _____

प्र. **2**. रिक्त स्थानों में उचित अक्षर लिखिए : **(Fill in the blank with the correct letter)** **2**

1. ट् + _____ = टौ

2. क् + ई = _____

प्र. **3**. सही वर्तनी वाले शब्द पर (◯) बनाओ : **(Circle the correct word)**
2

अ) सुड सूड सूँड सुँड

ब) खडिकी खिडकी खीडकी खिडकी

प्र. **4** रिक्त स्थानों की पूर्ति कीजिए : **(Fill in the blanks from the given words)**
2

(मैं, खरगोश, कछुआ)

1) रूप तालाब में कीचू _____ रहता था।

2) पहाडों पर _____ रहता हूँ।

प्र. **5**. किन्ही पाँच रंगो के नाम हिंदी में लिखिए। **(Write any five colour's name in Hindi)** **5**

1. _____ 2. _____ 3. _____

4. _____ 5. _____

प्र.**6**. किन्ही पाँच जंगली जानवरों के नाम हिंदी में लिखिए। **5**

(Write any five wild animals name in Hindi)

1. _____ 2. _____ 3. _____

4. _____ 5. _____

प्र. **7**. वचन बदलिए। **(Write the plural form of the given words)**

4

1) लडका – _____ 2) दुकान – _____

3) दौड – _____ 4) गाजर – _____

प्र. **8**. नीचे दिए गए प्रश्नों के उत्तर एक वाक्य में लिखिए। (कोई दो)

(Answer in one sentence)

2

1) दरजी कैसा था ?

उत्तर – _____

2) खरगोश को क्या पसंद था ?

उत्तर – _____

3) तोता क्या खाता है ?

उत्तर – _____

प्र. **9**. नीचे दिए गए अंग्रेजी अंको को हिन्दी अंको और शब्दों में लिखिए ।
6

(Write down the following English numbers in Hindi numbers & words)

English numbers	Hindi numbers	Hindi words
अ) 6	_____	_____
ब) 14	_____	_____
ब) 29	_____	_____

शुभकामनाएँ

ठाकुर विद्यामंदिर हायस्कूल एण्ड ज्युनिअर कॉलेज

विषय–मराठी तृतीय सत्र परीक्षा–**2016 .2017**

गुण – **30**

दिनांक – **05.04.2017** इयत्ता – तिसरी वेळ – **1**तास **30** मि.

नाव : _____ तुकडी : _____

पटकमांक :

प्र. **1**ला. रिकाम्या जागी योग्य स्वर लिहा. (Fill in the blanks with correct swar) **2**

अ ___ इ ई ___ ऊ ऋ ___ ऐ ओ ___ अं अः

प्र. **2**रा. रिकाम्या जागी योग्य व्यंजन लिहा. (Fill in the blanks with the correct vyanjan) **2**

य ___ ___ ___ ___

प्र. **3**रा. रिकाम्या जागी योग्य अक्षर लिहा. (Fill in the blanks with the correct letter)

2

1) स् + ओ = ___ 2) न् + ___ = ने

3) म् + ___ = मा 4) ___ + ई = की

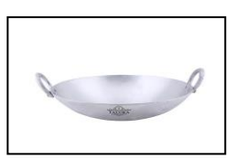

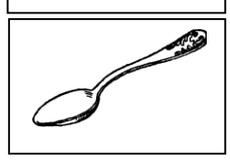

प्र. **4** था. चित्र व शब्दांच्या योग्य जोडया जुळवा. **5**

(Match the picture with words)

'अ' गट 'ब' गट

1) चमचा

2) हत्ती

3) घर

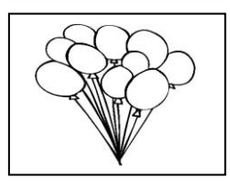

4) कढई

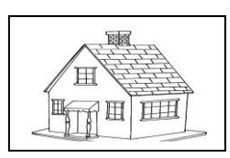

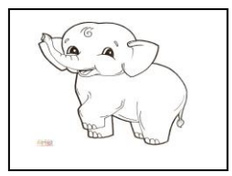

5) फुगे

प्र.5वा. अ) खालील इंग्रजी शब्दांचे अर्थ मराठीत लिहा.

4

(Write the meaning of the following words in Marathi)

1) beautiful - _____
2) wall - _____
3) coin - _____
4) hut - _____

ब) खालील मराठी शब्दांचे अर्थ इंग्रजीत लिहा.

4

(Write the meaning of the following words in English)

1) वाढदिवस - _____
2) अंग - _____
3) धमाल - _____
4) ऐटदार - _____

प्र. 6वा.अ) काय ते लिहा. (Name the following)

2

1) रंगीबेरंगी – _____

2) सुंदर – _____

ब) खालील शब्द पूर्ण करा.

2

(Complete the word)

1) शेपू_____ 2) _____डका

क) शब्द बनवा.

2

(Re-arrange the letter and make meaningful word)

1) न मा = _____ 2) क क ड = _____

3) स ई म = _____ 4) ल ण सू = _____

प्र. 7 वा. खालील प्रश्नांची एका शब्दात उत्तरे लिहा. (Answer in one word)

5

1) भिंगरी कशी फिरवली ? _____

2) मुलांचा दिवस कसा गेला ? _____

3) नदीच्या पाण्यात काय आहे ? _____

4) इलाच्या आईने मुलांना काय दिले ? _____

5) सहल कोठे गेली होती ? _____

हार्दिक शुभेच्छा

तिसरी – गणित (इंग्रजी माध्यम)

Maharashtra Vidya Pradhikaran, Pune-30

Pragat Shaikshanik Maharashtra

Educational Achievement Test

Summative Evaluation 2 : 2016-17

Standard : Third - Subject : Mathematics (Written)

Name of the Student : _____

Name of the School : _____

Cluster : _____ **Taluka :** _____ **District :** _____ **Date :** / 04 / 2017

Roll No. : ☐ **Div. :** ☐ **Marks obtained :** ☐

Teacher's Signature : _____ **Written marks :** 30

Each question carries one mark. Solve all questions.

Q. 1) Write the number in numerals.

Nineteen ☐

Q. 2) Write the number in words.

24 _____

Q. 3) Add.

	T	U
+	6	7
	2	3

Q. 4) Subtract.

	T	U
−	5	0
	1	6

Q. 5)

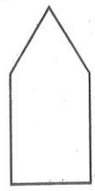

Write the edges of the given figure.

Number of edges = ☐

Q. 6) Sapana has ₹ 48 with her. Anita gave ₹ 51 to her. How many Rupees Sapana has now ?

Q. 7) Mary has 36 marbles. She gave 25 marbles to Imran. How many marbles are left with Mary ?

Q. 8) Write the given number in expanded form.

319 = ☐ + ☐ + ☐

Q. 9) Complete the pattern.

↑	→	↓	

Q. 10) Complete the number pattern.

6	16	26	36	

Q. 11) A vessel can hold maximum five litre of water. How many times do we have to pour water; using one litre bottle; to fill the vessel completely.

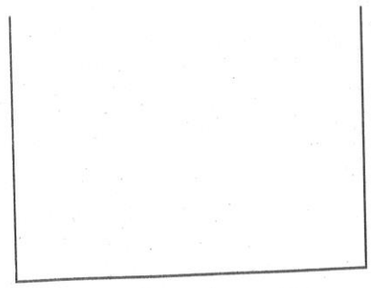

Vessel

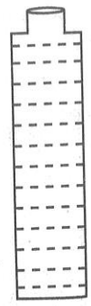

One litre bottle

Q. 12)

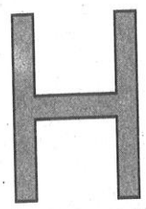

Draw a line, where you will have to fold, to show that the given figure is symmetrical.

Q. 13) Add.

	H	T	U
	5	7	0
+	4	2	6

Q. 14) Add.

	H	T	U
	6	1	2
+		3	8

Q. 15) Half kilogram sugar bags are kept for sale. If one kilogram sugar is to be purchased how many bags should be taken ?

Q. 16) In a garden there are 230 Gulmohar trees, 375 Champa trees and 160 Ashok trees. How many trees are there in the garden altogether ?

Q. 17) Subtract.

	H	T	U
	4	1	7
−	3	0	2

Q. 18) Subtract.

	H	T	U
	7	0	6
−	2	9	7

Q. 19) There are 168 students in a school. Out of them 92 are girls. How many boys are there ?

Q. 20) Multiply.

	H	T	U
		5	8
×			7

Q. 21) Multiply.

$9 \times 0 =$ ☐

Q. 22) Cost of a pen is ₹ 6. How much money is required to purchase 8 such pens ?

Q. 23) Multiply using Lattice Method. 47×5

×	40	7
5		

+

$47 \times 5 =$ ☐

With the help of information given in the table below write the answers of Q. 24 and 25 :

Sweets	Number of children who like it
Ladoos	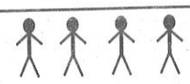
Jalebis	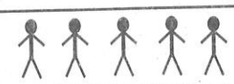
Pedhas	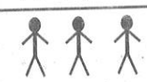
Gulabjamun	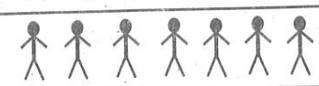

Q. 24) How many sweets are mentioned in the table ? ☐

Q. 25) How many children like Gulabjamun ? ☐

Q. 26) Divide.

$$6\overline{)56}$$

Q. 27) Observe the calendar. How many Saturdays are there in the month of April ?

April 2017						
Sun	Mon	Tue	Wed	Thu	Fri	Sat
30						1
2	3	4	5	6	7	8
9	10	11	12	13	14	15
16	17	18	19	20	21	22
23	24	25	26	27	28	29

Q. 28)

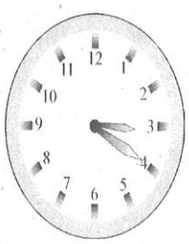

Write the time shown in the clock.

past

Q. 29)

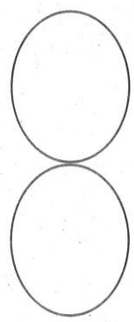

Colour half part of the figure.

Q. 30) Observe the example of division. Write the proper number in the given boxes.

$$\begin{array}{r} 12 \\ 5\overline{)61} \\ -5 \\ \hline -11 \\ 10 \\ \hline 01 \end{array}$$

Dividend	
Divisor	
Quotient	
Remainder	

प्रथम भाषा : इंग्रजी – इयत्ता : तिसरी

Maharashtra Vidya Pradhikaran, Pune-30

Pragat Shaikshanik Maharashtra

Educational Achievement Test

Summative Evaluation 2 : 2016-17

Standard : Third - Subject : English (Written)

Name of the Student : _____

Name of the School : _____

Cluster : _____ **Taluka :** _____ **District :** _____ **Date :** / 04 / 2017

Roll No. : [ ] **Div. :** [ ] **Marks obtained :** [ ]

Teacher's Signature : _____ **Written marks :** [30]

Q. 1. Listen and Write. (5 Marks)

1) _____ 2) _____

3) _____ 4) _____

5) _____ 6) _____

7) _____ 8) _____

9) _____ 10) _____

Read the given passage.

> Once there was a donkey who had worked long and hard for his master. Now he had grown weak and could not do much work. So, his master began to treat him unkindly. He even began to starve the donkey. He wanted to save the money he spent on the donkey's food. In the end, the poor donkey left the house. He believed he still had a good strong singing voice. So he decided to go to Bremen town and earn his living as a town musician. On the way, he met an old dog. He, too, had been kicked out of the house by a cruel master.

Now answer the following questions. (5 Marks)

Q. 2. Whom did the donkey meet on the way ? (1 Mark)
(Circle the correct answer.)

a) his master

b) a musician

c) an old dog

Q. 3. How did the master treat the donkey ? (2 Marks)

_____

_____

_____

Q. 4. What did the donkey decide to do after leaving the house ? (2 Marks)

_____

_____

_____

Q. 5.

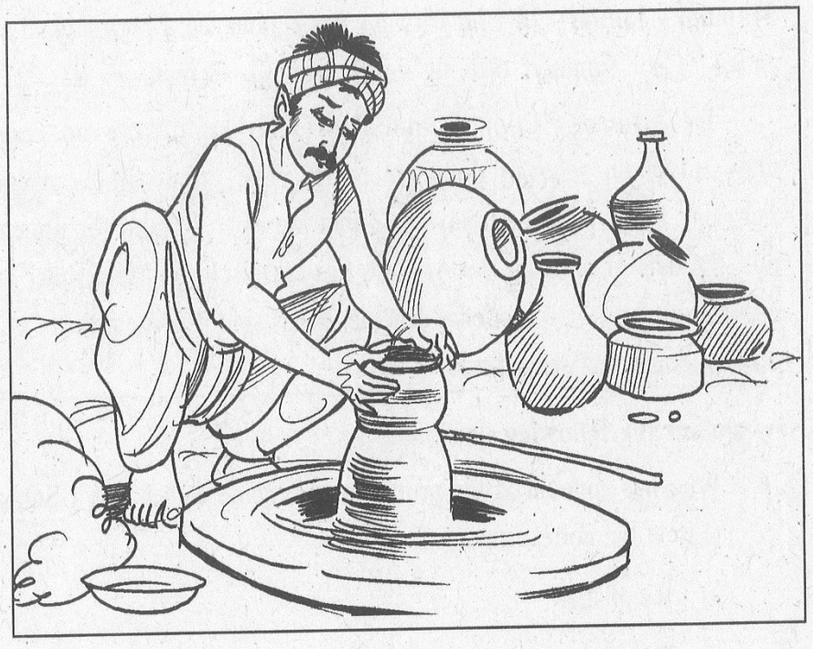

Here is a potter. Frame any five questions that you would like to ask him about his work. (5 Marks)

Read the given news.

Jet Airways announces Summer sale, Tickets from Rs. 921

Mumbai - January 26 : Jet Airways has announced a promotional scheme called, "Cool Summer" offering tickets from an all inclusive Rs. 921.

Jet Airways "Cool Summer" offer is applicable on economic class travel on selected domestic routes. The offer will be opened till February 14, 2017. Jet Airways said that the offer is valid for fifteen days, post the date of booking. Jet Airways has not disclosed the number of seats on offer under the promotional scheme. It has said that the offer is available on first come first serve basis.

Now answer the following questions.

Q. 6. Who has announced the promotional scheme called "Cool Summer" ? (Circle the correct answer.) (1 Mark)

a) Kingfisher

b) Domestic Airways

c) Jet Airways

Q. 7. The offer is available on _____ (2 Marks)
(Circle the correct answer.)

a) first come first serve basis.

b) last come first serve basis.

c) lucky draw basis.

Q. 8. What is the validity of the offer ? (2 Marks)

_____

_____

_____

Q. 9.

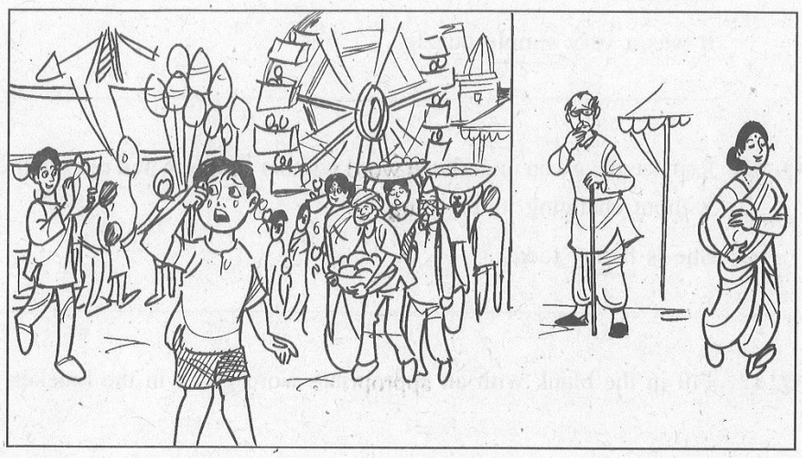

Observe the given picture. Develop a story based on it. (5 Marks)

Q. 10. Replace the given underlined word with its synonym and rewrite the sentence. (1 Mark)

It was a very <u>simple</u> puzzle.

_____

Q. 11. Replace the given underlined word with its antonym and rewrite the sentence without changing its meaning. (1 Mark)

She is <u>happy</u> today.

_____

Q. 12. Fill in the blank with an appropriate word given in the bracket. (1 Mark)

Man lives in house, lion lives in _____. (burrow, kennel, den)

Q. 13. Rewrite the sentence with the appropriate word given in the bracket. (1 Mark)

I saw a _____ protecting us at _____. (night / knight)

Q. 14. Rewrite the given sentence using the correct punctuation. (1 Mark)

Wow what a nice car.

_____

■■■